IDENTIFY THE DOMINANT COLOR IN EACH PAIR

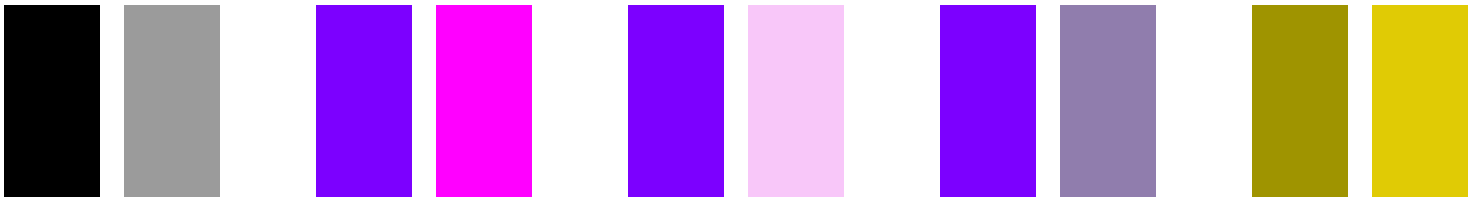

A B C D E

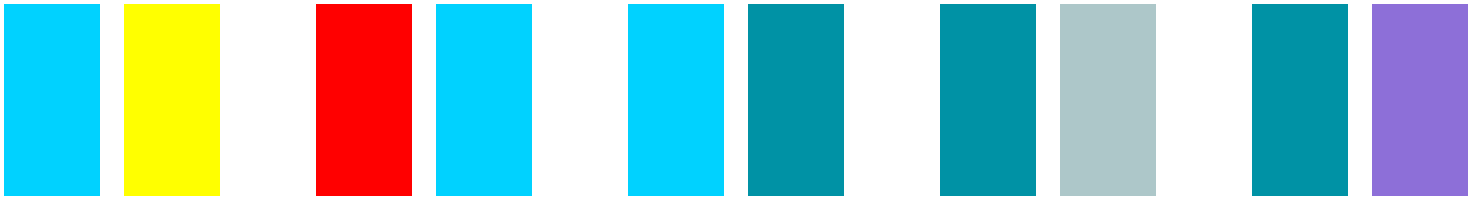

A B C D E

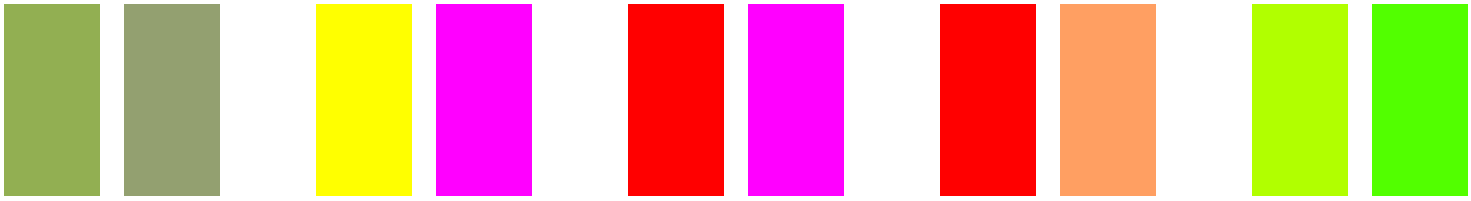

A B C D E

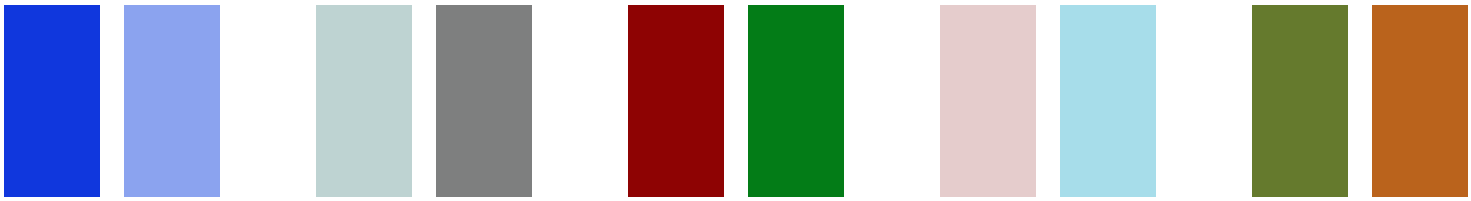

A B C D E

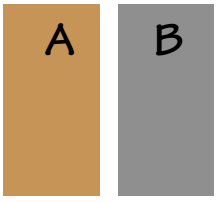

WHICH IS MORE DOMINANT?

NOTE: ALL THE "A" SWATCHES ARE THE SAME COLOR. The same is true for all the "B"s.

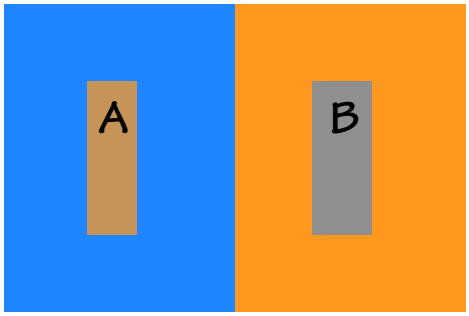

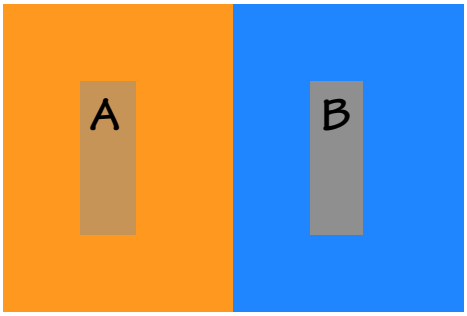

WHICH IS MORE DOMINANT?

WHICH IS MORE DOMINANT?